Tom likes to be healthy.

He loves drinking water!

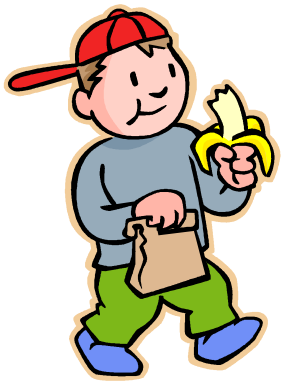

At 5 o'clock he drinks 2 cups of water .

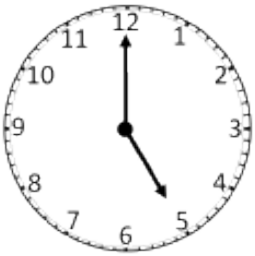

**THINK**

Is this a morning or an Afternoon time

5am or 5pm

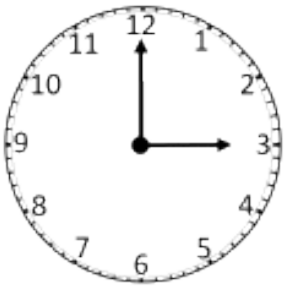

Then every 2 hours he drinks two more cups until

At 3 o'clock he drinks 3 more cups before he goes to football.

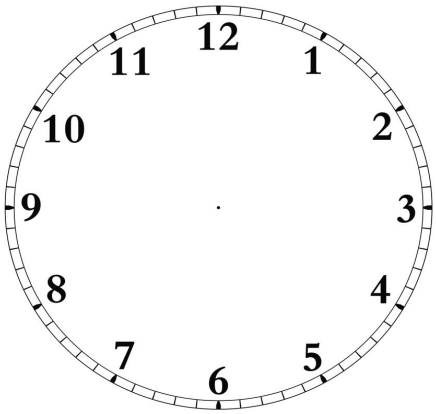

Altogether how many cups does he drink in 1 day?

cups